Week 6 Lesson 3 Questions

Telling the Time

RED

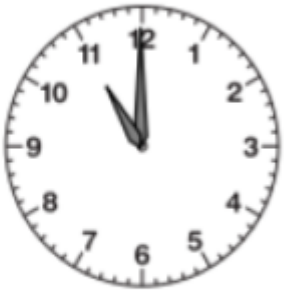

1.

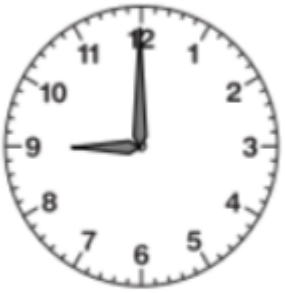

2

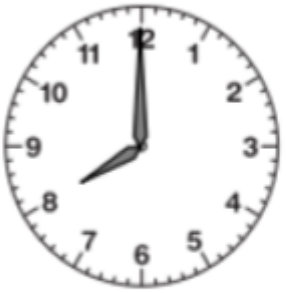

3

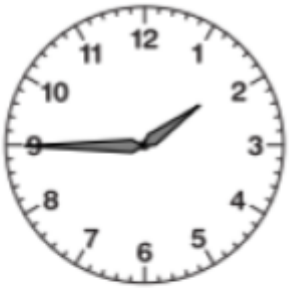

4

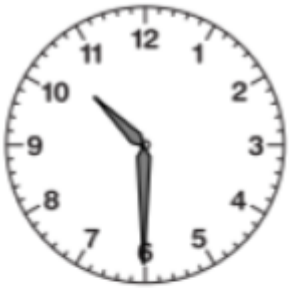

5

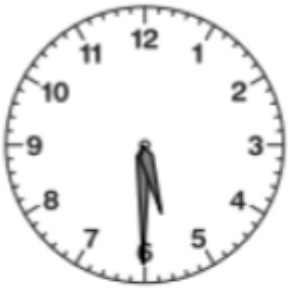

6

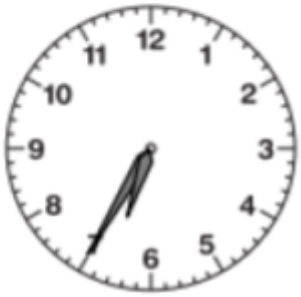

7

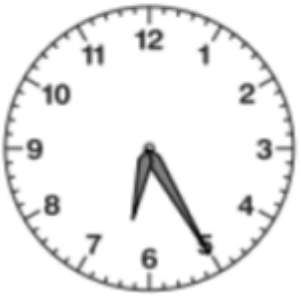

8

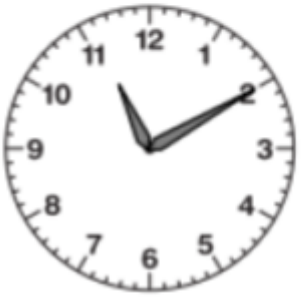

9

YELLOW

1

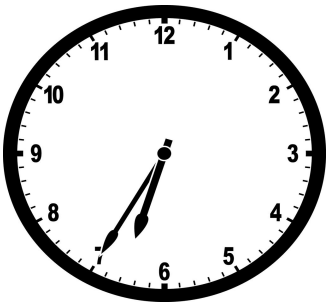

2

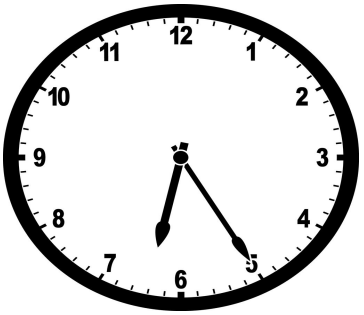

3

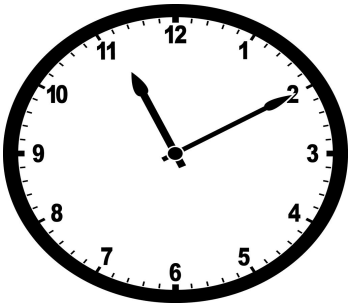

4

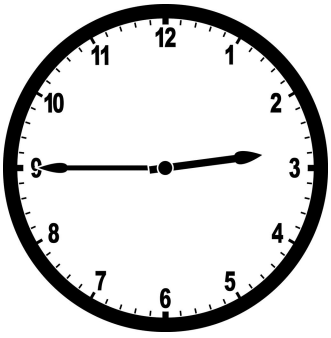

5

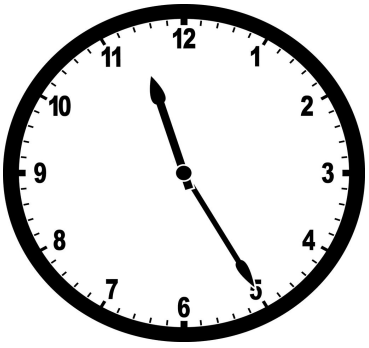

6

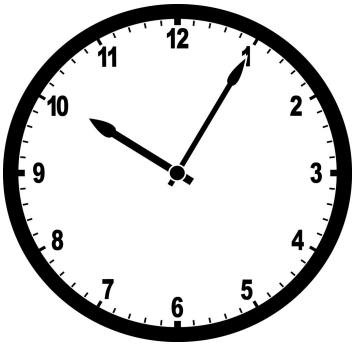

7

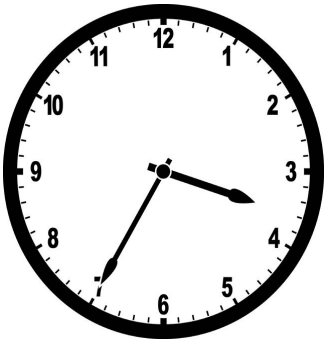

8

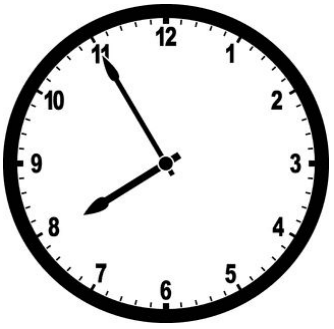

9

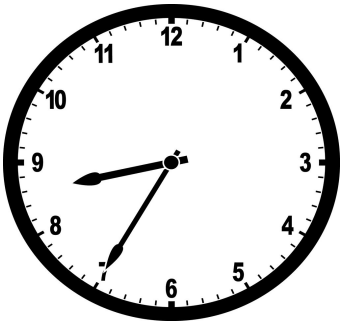

GREEN

1

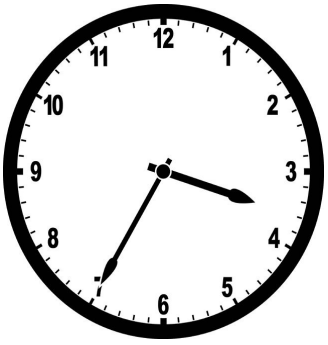

2

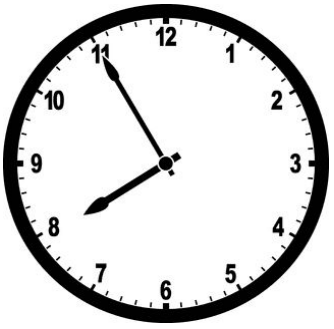

3

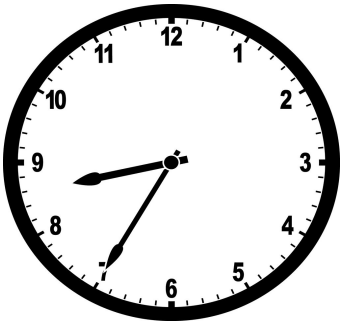

4

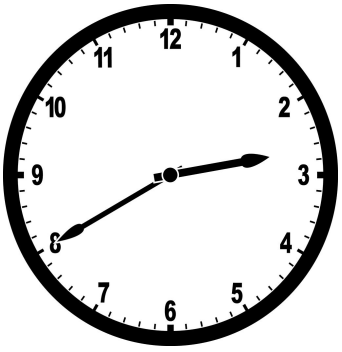

5

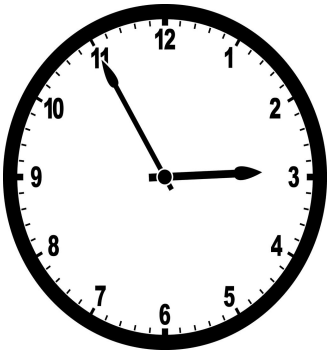

6

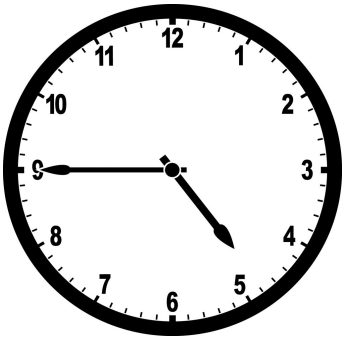

7

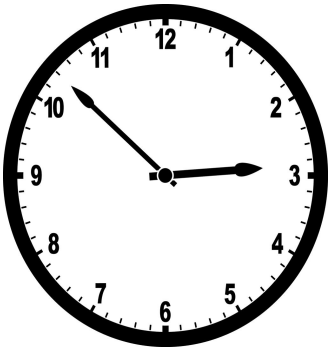

8

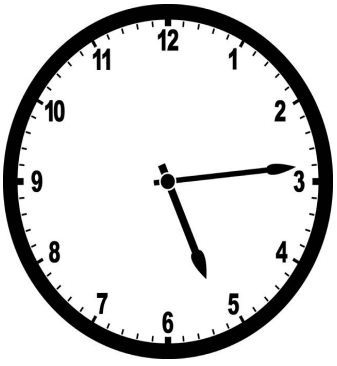

9

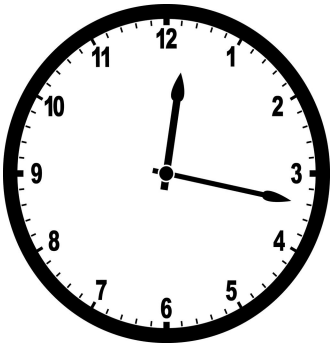