Can I solve any 4d + 2/3d?

Fast five - answers on the next slide

1) What is half of 900?

2) 4000 x 7 =

3) 450 ÷ 9 =

4)

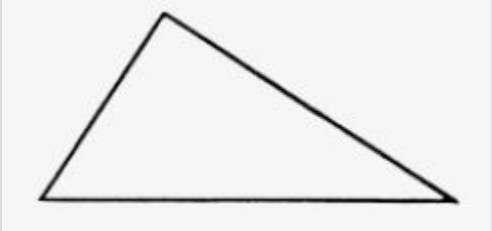

What type of triangle is this?

5) 4537 - 375 =

Fast five – answers

1) What is half of 900? 450

2) 4000 x 7 = 28 000 (smile multiplication)

3) 450 ÷ 9 = 50

4)

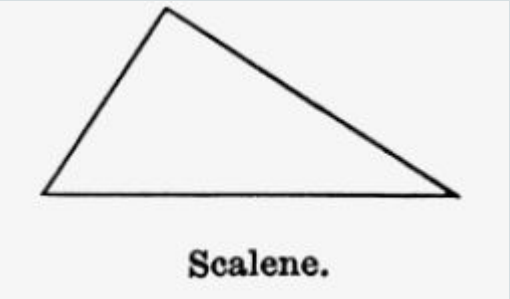

What type of triangle is this?

5) 4537 - 375= 4162

When adding together a 4-digit numbers and a 2-difit or 3-digit number, we need to remember to use the column method.

By doing this, it helps to clearly lay out our working out and keeps the numbers with their correct place value. Take care to line up the numbers correctly.

4362 + 419 =

	Th	H	T	O
	4	3	6	2
+		4	1	9

When adding together two 3-digit numbers, we need to remember to use the column method.

By doing this, it helps to clearly lay out our working out and keeps the numbers with their correct place value. Take care to line up the numbers correctly.

4362 + 419 =

Once the numbers are in the correct positions, we add the numbers in each column!

	Th	H	T	O
	4	3	6	2
+		4	1	9

If the answer is more than 10, the number of units goes in the original column, and the tens gets carried onto the next column on the left. This is written in small underneath the line.

4362 + 419 =

	Th	H	T	O
	4	3	6	2
+		4	1	9
				1
		1		

2 + 9 = 11

When calculating the next column's addition, we need to also remember the ones that we carried over too!

4362 + 419 =

	Th	H	T	O
	4	3	6	2
+		4	1	9
			8	1
			1	

60+10 = 70

70+10 = 80

We need to remember to add this onto the next addition!

4362 + 419 = 781

	Th	H	T	O
	4	3	6	2
+		4	1	9
	4	7	8	1

300+400 = 700

On scrap paper or in the back of your book, practice this question!

6 591 + 274 =

	Th	H	T	O
	6	5	9	1
+		2	7	4

On scrap paper or in the back of your book, practice this question!

6 591+274 = 6 865

	Th	H	T	O
	6	5	9	1
+		2	7	4
		8	6	5
		1		

1 + 4 = 5

90 + 70 = 160

500 + 200 = 700 + 100 = 800

6000 + 0 = 6000

On scrap paper or in the back of your book, practice this question!

7623 + 794 =

	Th	H	T	O
+				

Here’s the answer:

7 623+794=8 417

	Th	H	T	O
	7	6	2	3
+		7	9	4
	8	4	1	7
	1	1	1	

Activity:

Solve the questions for your activity>

Remember to use your columns – these help your work be clear and stop any confusion!