Summer Week 6 Maths Lesson 4

Can I tell the time (analogue and digital)?

Red:

Write the time shown on each clock.

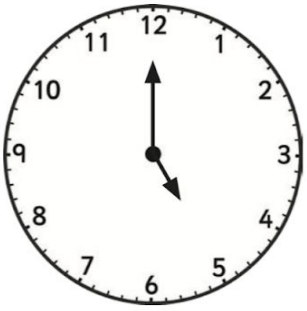

_____

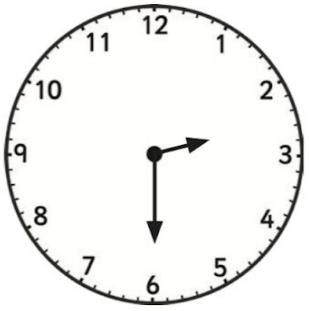

_____

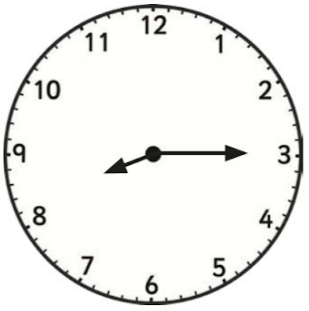

_____

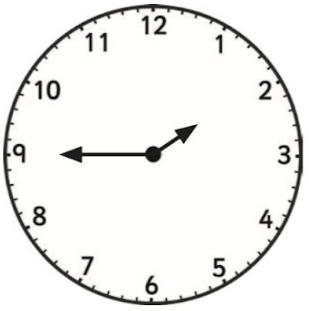

_____

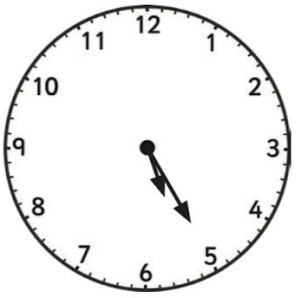

_____

_____

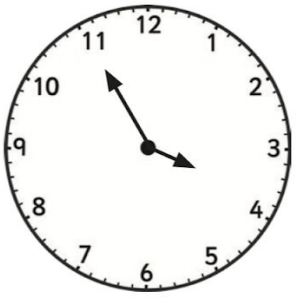

_____

_____

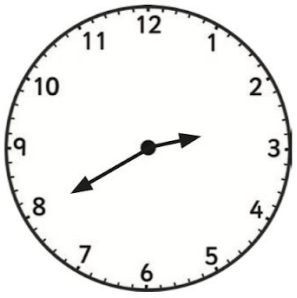

_____

_____

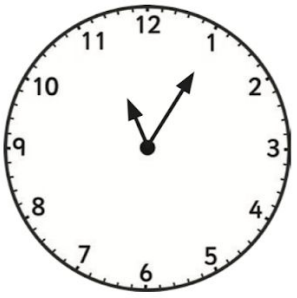

_____

_____

c)

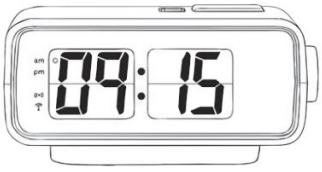

_____

d)

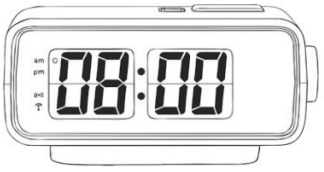

_____

e)

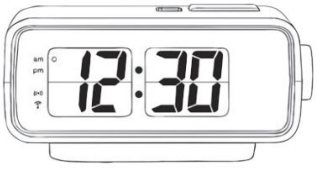

_____

f)

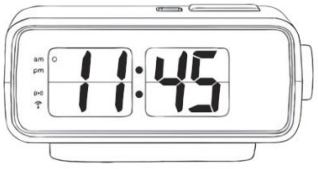

_____

Summer Week 6 Maths Lesson 4

Can I tell the time (analogue and digital)?

Yellow: Write the time shown on each clock.

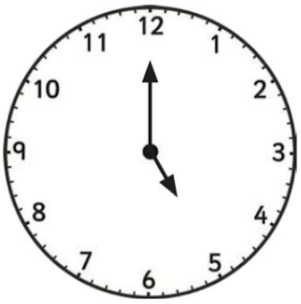

_____

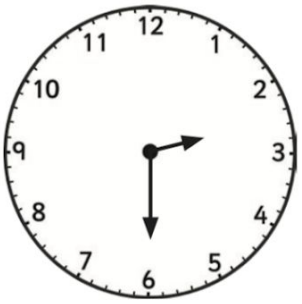

_____

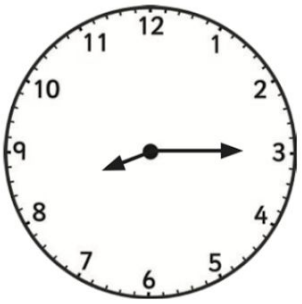

_____

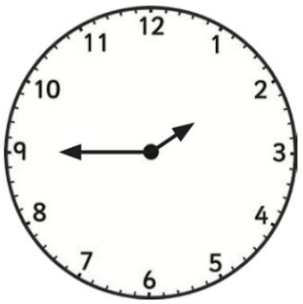

_____

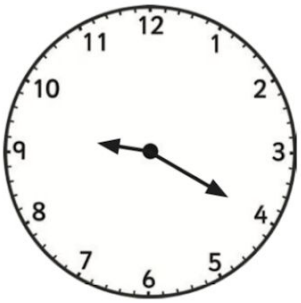

_____

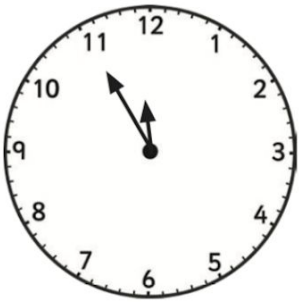

_____

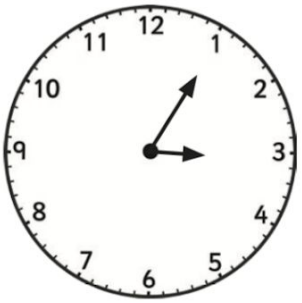

_____

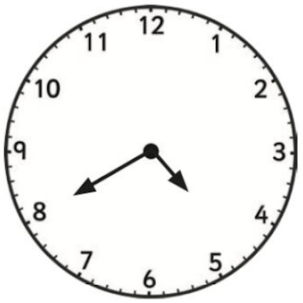

_____

e)

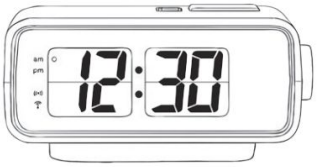

_____

f)

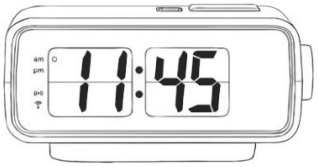

_____

c)

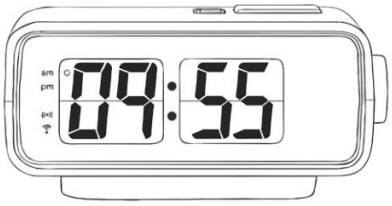

_____

d)

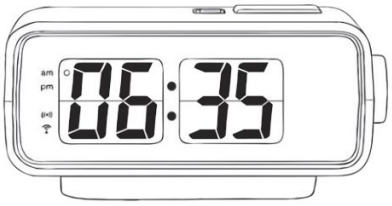

_____

Summer Week 6 Maths Lesson 4

Can I tell the time (analogue and digital)?

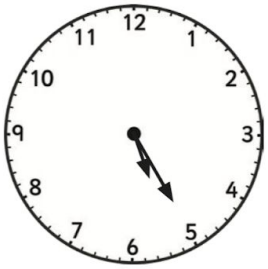

Green: You will focus on all the times we have covered in these slides, and some times that are between the bigger numbers. Remember that each stick between the numbers represents 1 minute.

_____ _____ _____ _____

_____ _____ _____ _____

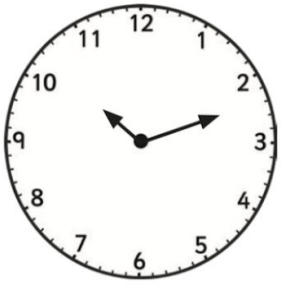

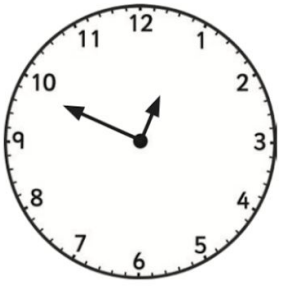

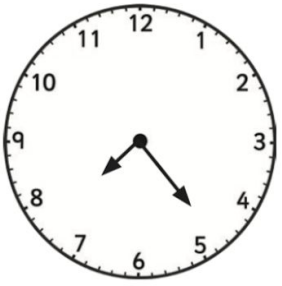

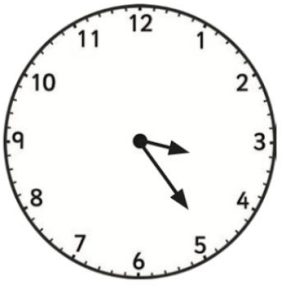

_____ _____ _____ _____

c)

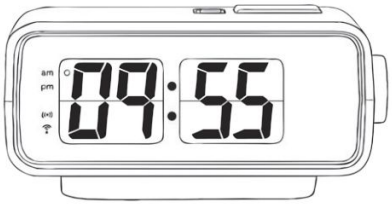

_____

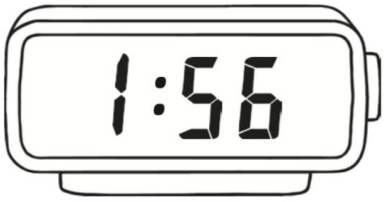

d)

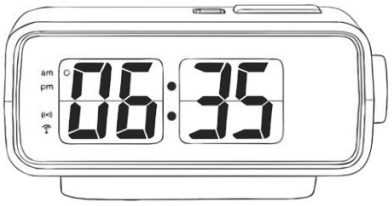

_____

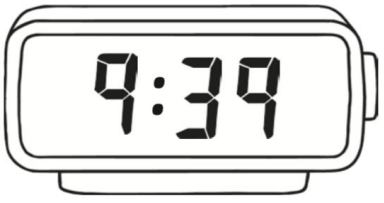