Year 4 Summer week 5 Maths lesson 1

Red

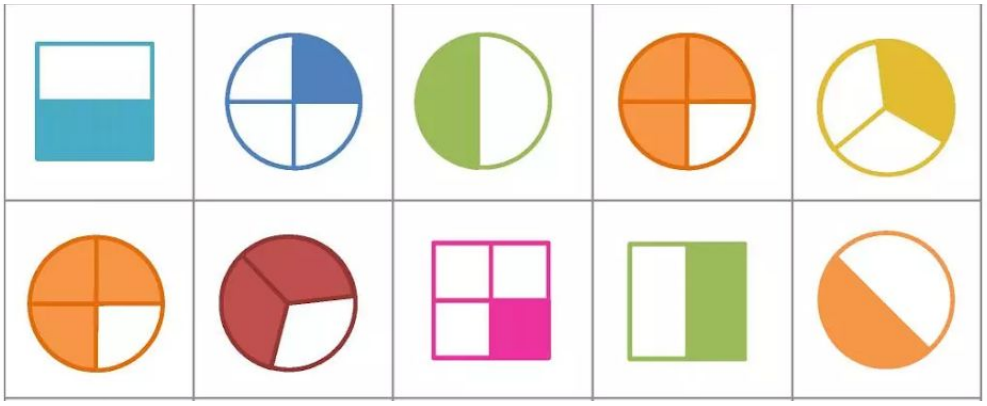

What fraction is shaded in each of these shapes?

Yellow

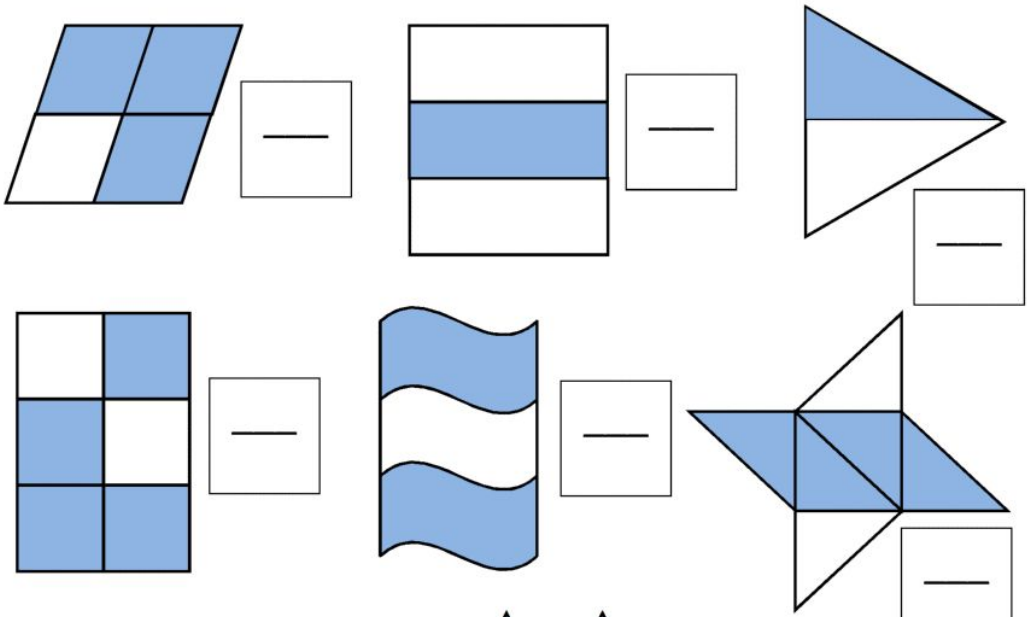

What fraction is shaded in each of these shapes?

Year 4 Summer week 5 Maths lesson 1

Green

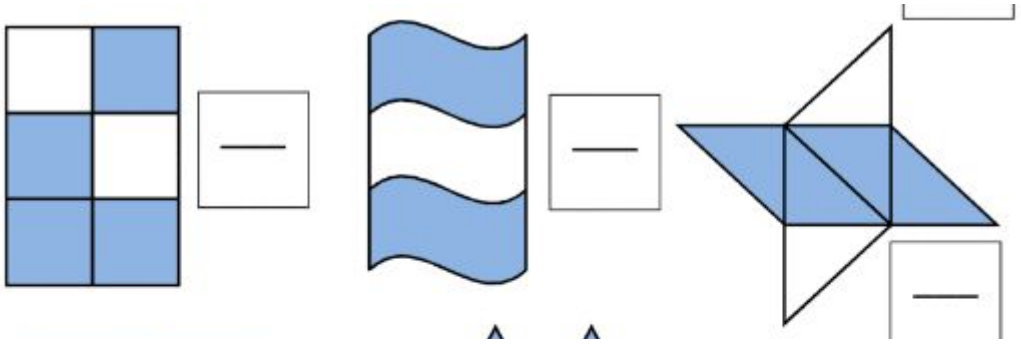

Can you complete the fraction that is shaded.

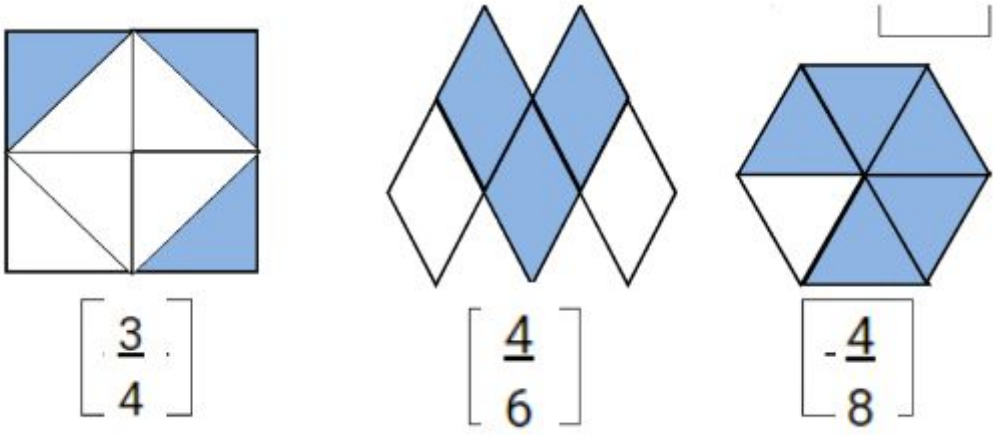

Look at the following shapes. I have written the fraction that I think is shaded. Can you tell me whether I am correct or incorrect and how you know?