Red task: Identify the right angles. Use an angle finder if you have made one)

1. 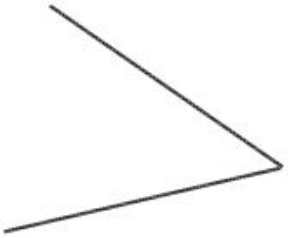	2. 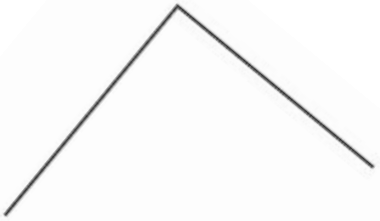
3. 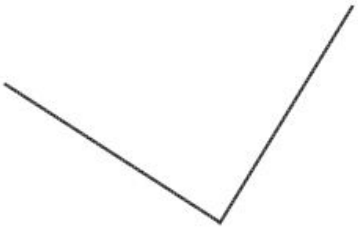	4. 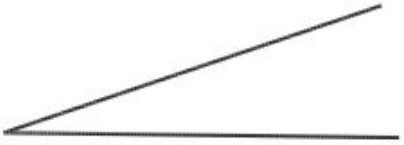
5. 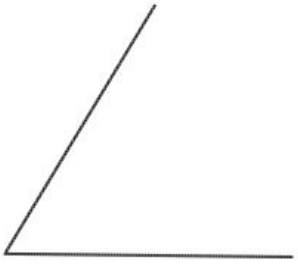	6. 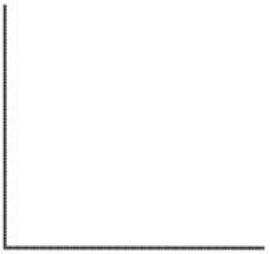

7. 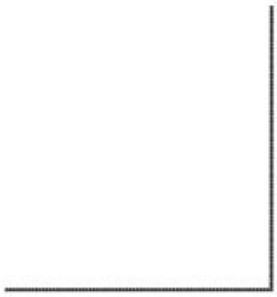	8. 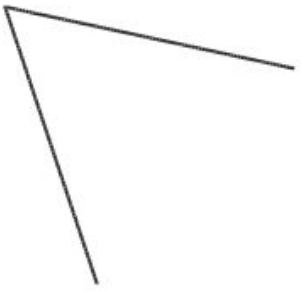

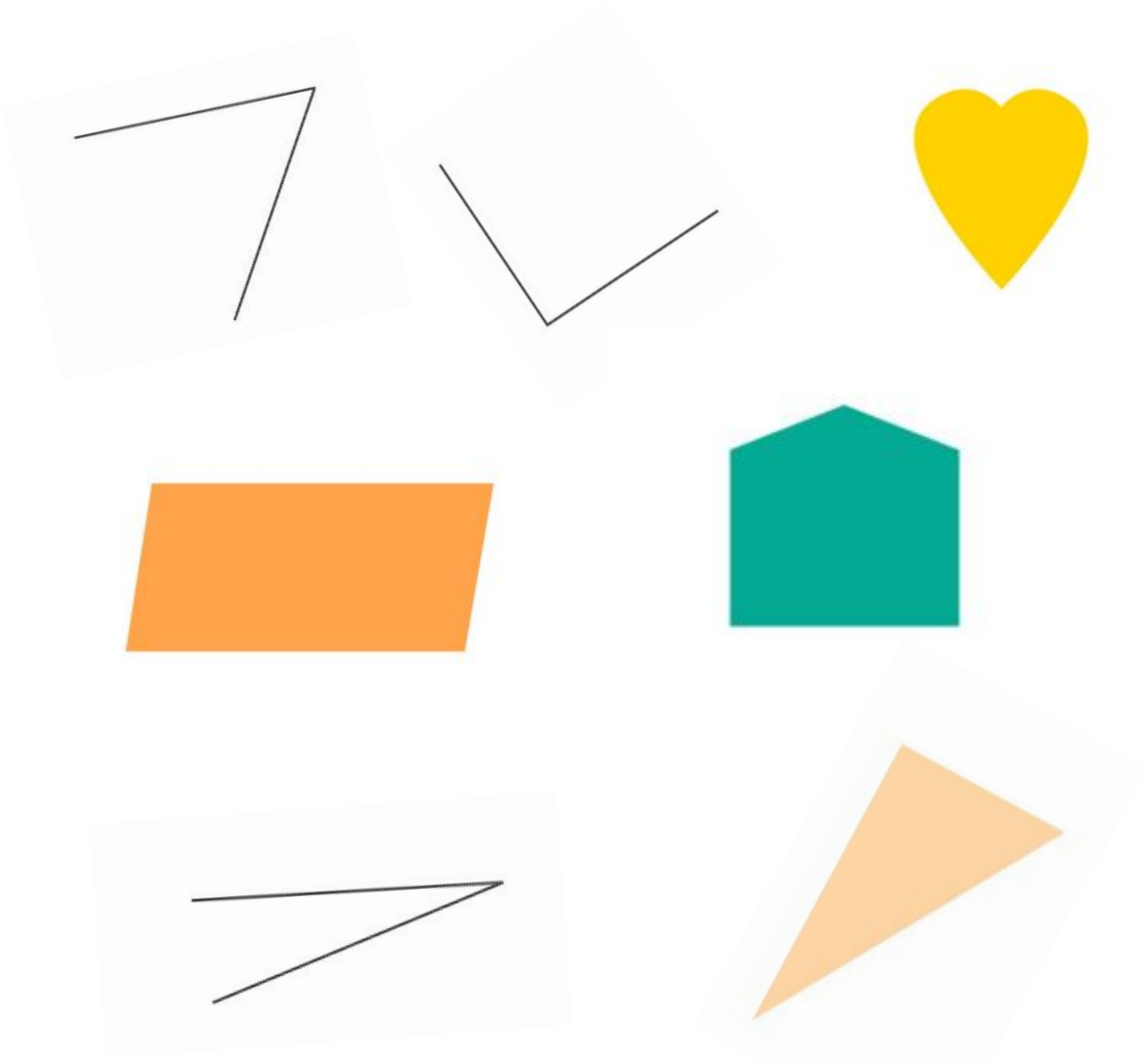

Yellow task: Can you find the right angles?

Which of these have no right angles?

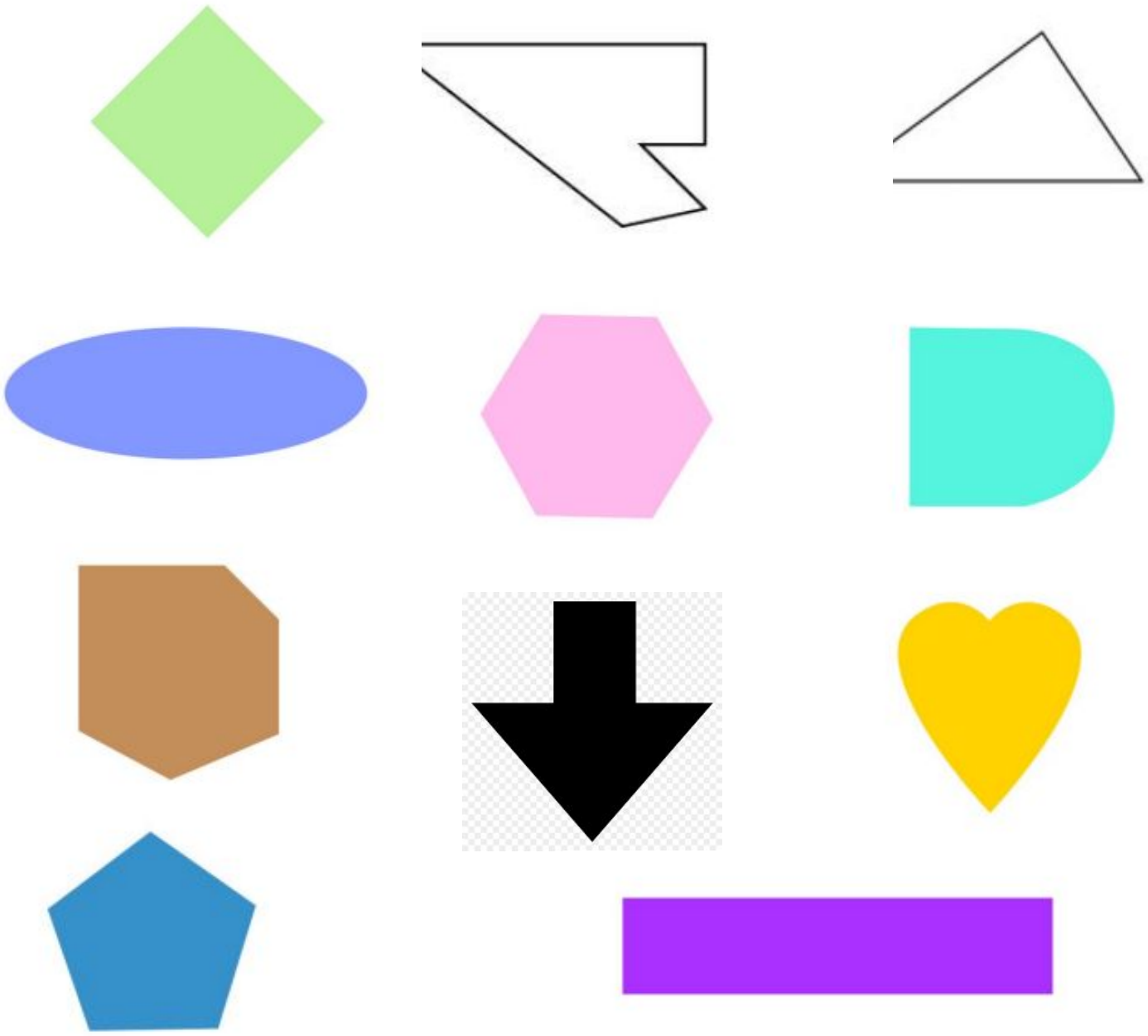

Green task: Can you sort these shapes into three categories?

No right angles	1 right angle	More than one right angle

Extension: Can you find anything around your house that has a right angle?