Red

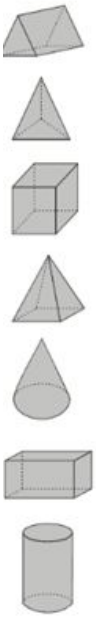

Name of shape	What shapes are the faces?	Which net?
Triangular prism	2 triangles, 3 rectangles	C

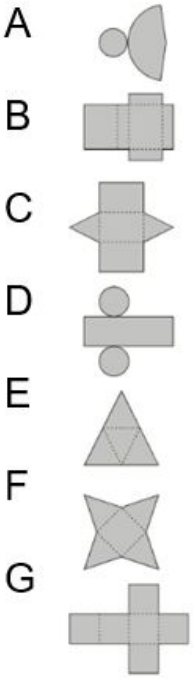

What shape will this net make?

1.

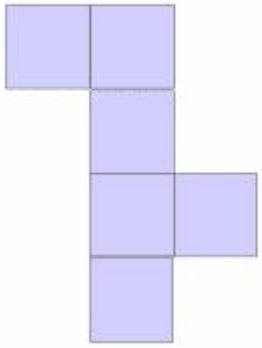

Yellow

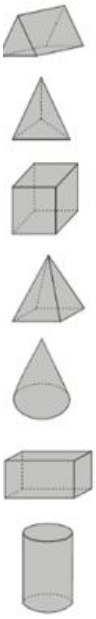

Name of shape	What shapes are the faces?	Which net?
Triangular prism	2 triangles, 3 rectangles	C

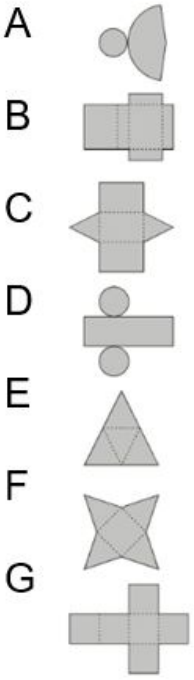

Which of the following nets make cubes?

1.

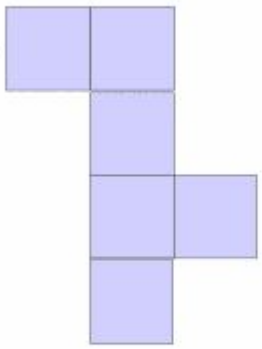

2.

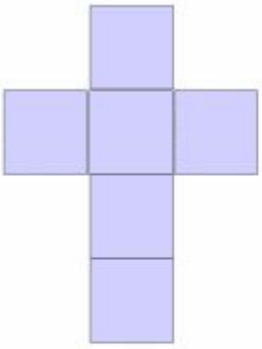

3.

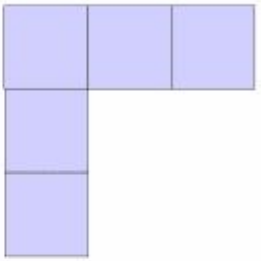

4.

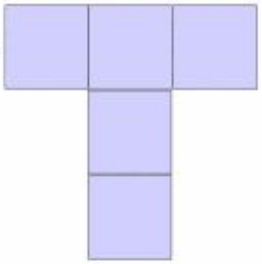

5.

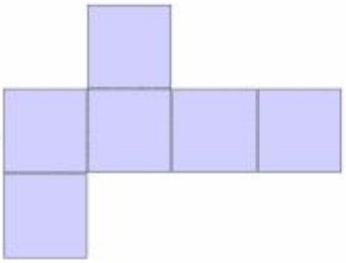

6.

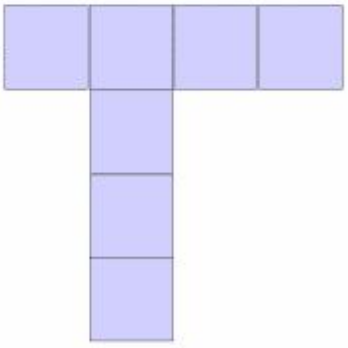

7.

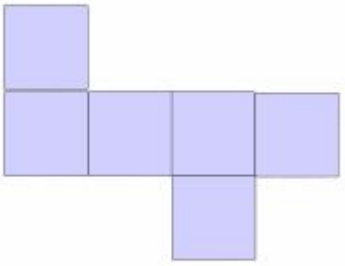

Green

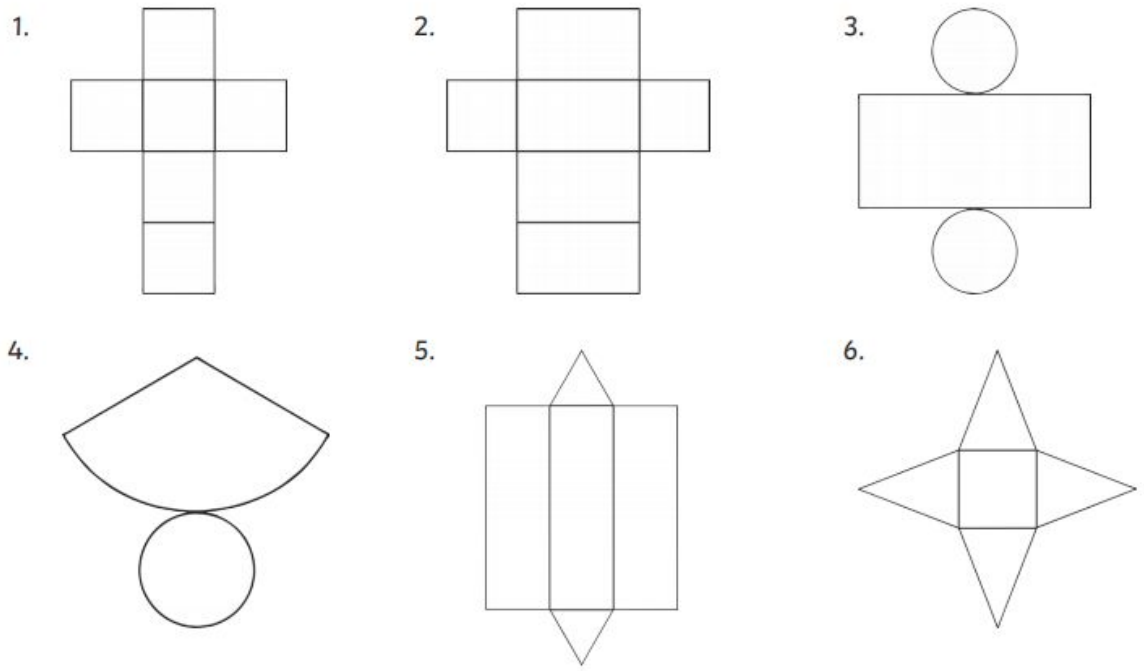

What shapes do these nets make?

Draw your own net of a cube, and make it if you can. Try and use a ruler to draw your lines precisely.