RED:

1)

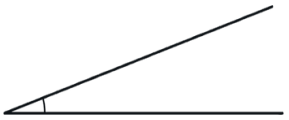

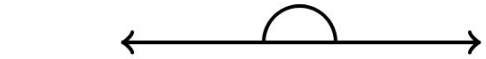

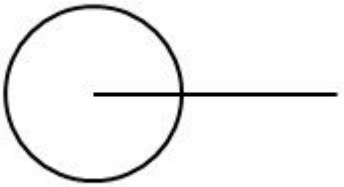

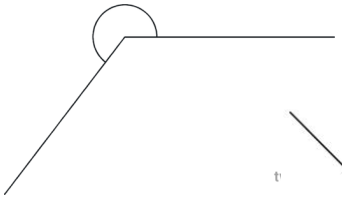

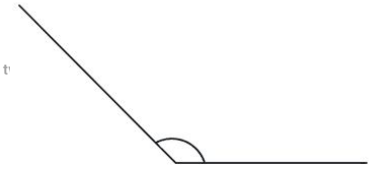

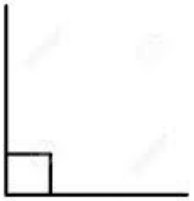

Match the angles to the correct names:

Acute Angle

Right Angle

Reflex Angle

Straight Angle

Full Angle

Obtuse Angle

2) What angle is this?
3)

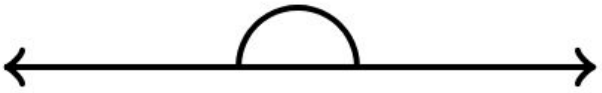

How many degrees does this angle have?

4)

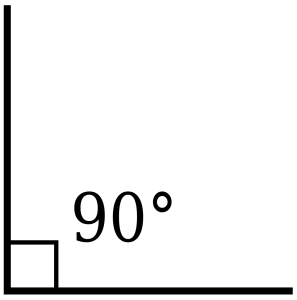

What angle is this?

5)

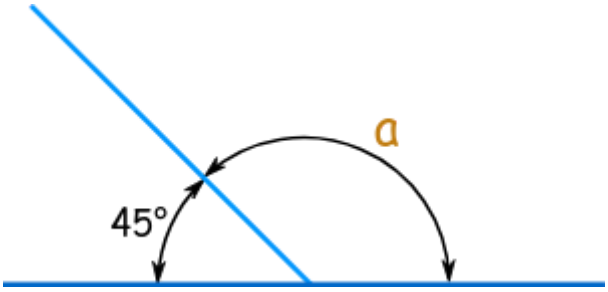

Find the missing angle (*a)*

6)

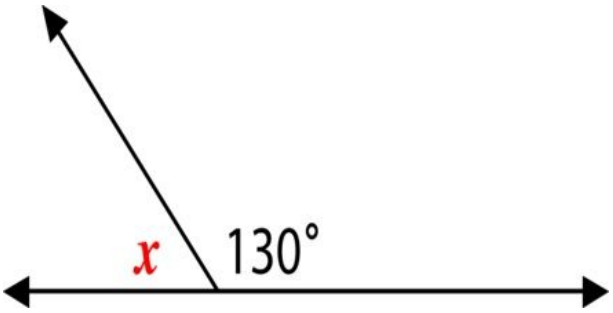

Find the missing angle (*x*)

YELLOW:

1)

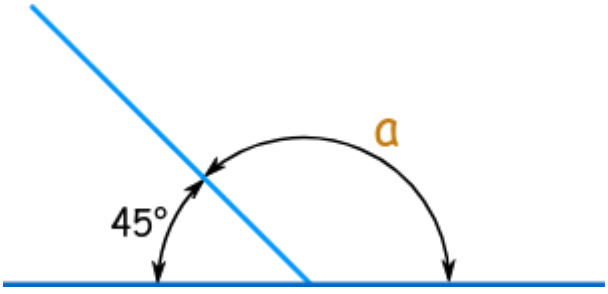

Find the missing angle (*a)*

2)

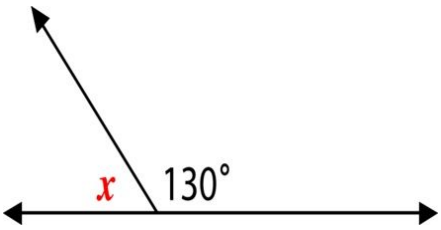

Find the missing angle (*x*)

3)

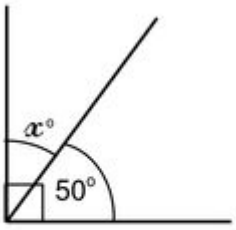

Find the missing angle

4)

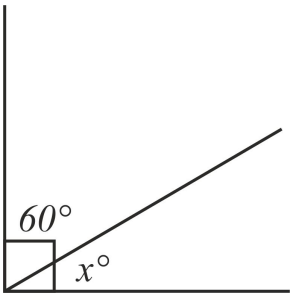

Find the missing angle

5)

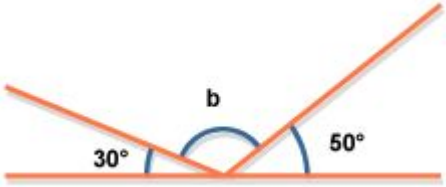

Find the missing angle (*b*)

6)

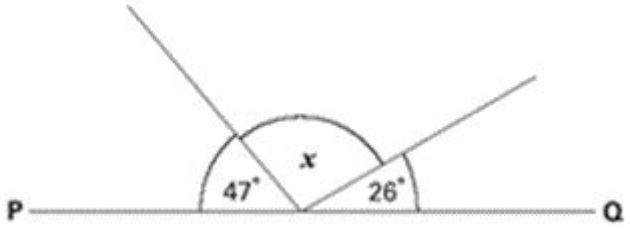

Find the missing angle (x)

GREEN:

1)

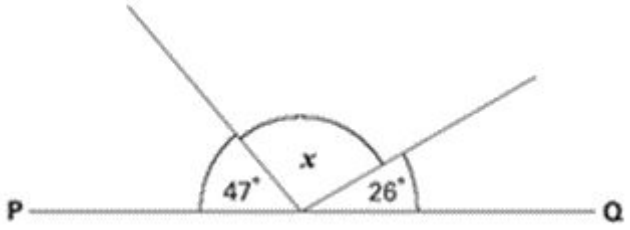

Find the missing angle (x)

2)

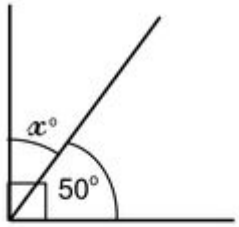

Find the missing angle

3)

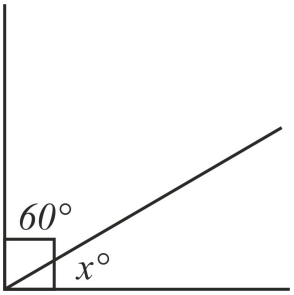

Find the missing angle

4)

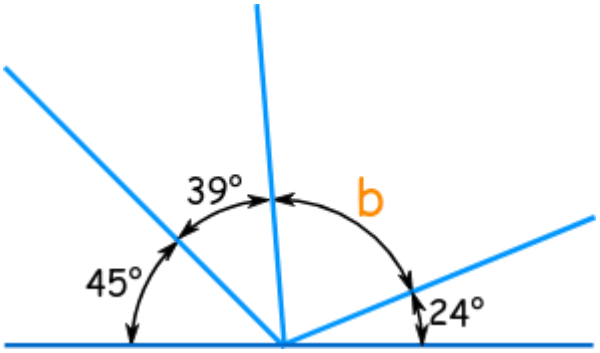

Find the missing angle

5)

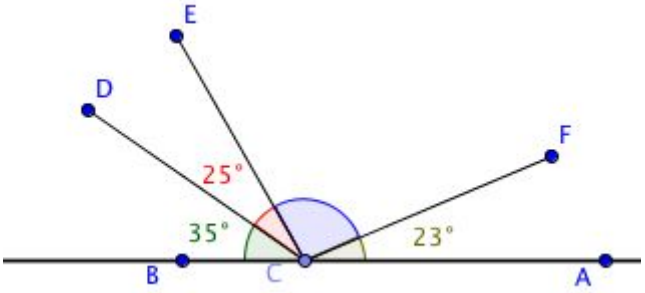

Find the missing angle

6)

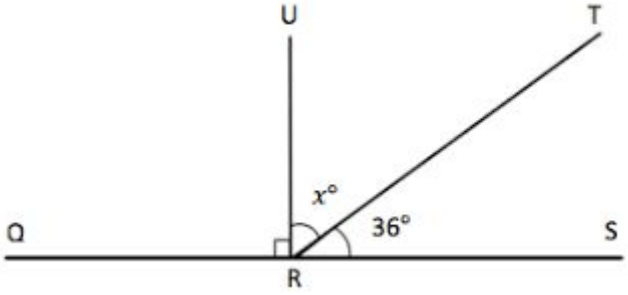

Find the missing angle